ચાલો ગણિત પાકૂં કરીએ.

(૧ થી ૨૦ સુધી સંખ્યાજ્ઞાન) ગુજરાતી , English

ક્રમ	વિગત	નીચે ક્લીક કરો.
1	**૧ થી ૧૦ સુધી-પહેલા,પછી,વચ્ચેની સંખ્યા લખો.**	**પેપર-૧**
2	૧ થી ૨૦ સુધી-પહેલા,પછી,વચ્ચેની સંખ્યા લખો.	**પેપર-૨**
3	**1 to 10 Eng--write the fllowing number.**	**Paper-1**
4	**1 to 20 Eng--write the fllowing number.**	**Paper-2**

SURESH.V.PATEL

Motakaranpura pri.school

Ta:-Detroj

(M):-9979276293

sureshvarmora.blogspot.com

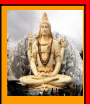

ઉપયોગ માટે નીચેની માહિતી વાંચજો.

જેથી કાગળ ન બગડે.....

→ **ઉપયોગ કરવા માટે પ્રથમ કોઈપણ ટેસ્ટ પેપર ઉપર ક્લિક કરી સીટ ખોલો.**

→ **ટાઈટલ બારમાં રાઈટ ક્લિક કરી "Print preview" અથવા "Quich print" ક્લિક કરો.**

→ **ટાઈટલ બારમાં "Print preview "ક્લિક કરીને Print preview માં " Next page " તેમજ "Previous page" જો બતાવતાં હોયતો Print preview માંથી બહાર નીકળી પેજ સેટ કરો.પછી સેવ કરો." Next page " તેમજ "Previous page" તપાસો. હવે " Next page " તેમજ "Previous page" જો ન બતાવતાં હોયતો " Quich print" ઉપર ક્લિક કરો.**

નામ:- _____ ધોરણ:- _____ રોલનંબર:- _____

શાળા:- _____ તારીખ:- _____ પેપરનંબર:- 45

INDEX-પર જવા અહી ક્લિક કરો. **45** અહીં ૧ થી ૫૦ સુધી નંબર બદલી પેપર પ્રિન્ટ આપો.

પ્રશ્ન:- નીચેની સંખ્યાના આધારે જવાબ લખો.

ÿ	1	2	3	4	5	6	7	8	9	10

(૧). 3 પહેલાં અને પછી શું આવે?

	3	

(૨). 6 પહેલાં અને પછી શું આવે?

	6	

(૩). 8 પહેલાં અને પછી શું આવે?

	8	

(૪). 7 પહેલાં અને પછી શું આવે?

	7	

(૫). પહેલાંની સંખ્યા લખો.

		8

(૬). પહેલાંની સંખ્યા લખો.

		9

(૭). પછીની સંખ્યા લખો.

4		

(૮). પછીની સંખ્યા લખો.

1		

(૯). વચ્ચેની સંખ્યા લખો.

6		8

(૧૦). વચ્ચેની સંખ્યા લખો.

1		3

નામ:- _____ ધોરણ:- _____ રોલનંબર :- _____

શાળા:- _____ તારીખ:- _____ પેપરનંબર :- 40

INDEX-પર જવા અહી ક્લિક કરો.

40

અહીં ૧ થી ૫૦ સુધી નંબર બદલી પેપર પ્રિન્ટ આપો.

પ્રશ્ન:- નીચેની સંખ્યાના આધારે જવાબ લખો.

1	2	3	4	5	6	7	8	9	10
11	12	13	14	15	16	17	18	19	20

(૧). 15 પહેલાં અને પછી શું આવે?

	15	

(૨). 19 પહેલાં અને પછી શું આવે?

	19	

(૩). 14 પહેલાં અને પછી શું આવે?

	14	

(૪). 16 પહેલાં અને પછી શું આવે?

	16	

(૫). પહેલાંની સંખ્યા લખો.

		19

(૬). પહેલાંની સંખ્યા લખો.

		12

(૭). પછીની સંખ્યા લખો.

14		

(૮). પછીની સંખ્યા લખો.

13		

(૯). વચ્ચેની સંખ્યા લખો.

18		20

(૧૦). વચ્ચેની સંખ્યા લખો.

10		12

Name:- _____ Std:- _____ Roll No:- _____

School:- _____ Data:- _____ Paper No:- 40

INDEX-પર જવા અહી ક્લિક કરો.

40

અહા ૧ થા ૫૦ સુધા નંબર બદલી પેપર પ્રિન્ટ આપો.

Que:- write the fllowing number.

ÿ	1	2	3	4	5	6	7	8	9	10

(1). Write the before and after nomber

	8	

(2). Write the before and after nomber

	7	

(3). Write the before and after nomber

	4	

(4). Write the before and after nomber

	5	

(5). Write before nomber

		9

(6). Write before nomber

		7

(7). Write after nomber

6		

(8). Write after nomber

1		

(9). Write between the nomber

5		7

(10). Write between the nomber

3		5

Name:- _____ Std:- _____ Roll No:- _____

School:- _____ Data:- _____ Paper No:- 40

INDEX-પર જવા અહી ક્લિક કરો.

40

અહી ૧ થી ૫૦ સુધી નંબર બદલી પેપર પ્રિન્ટ આપો.

Que:- write the fllowing number.

ÿ	1	2	3	4	5	6	7	8	9	10
ÿ	11	12	13	14	15	16	17	18	19	20

(1). Write the before and after nomber

	15	

(2). Write the before and after nomber

	19	

(3). Write the before and after nomber

	14	

(4). Write the before and after nomber

	16	

(5). Write before nomber

		19

(6). Write before nomber

		12

(7). Write after nomber

14		

(8). Write after nomber

13		

(9). Write between the nomber

18		20

(10). Write between the nomber

10		12