Identify each of the following organisms as photosynthesizers or non-photosynthesizers.

- Number a piece of paper 1-26.

- Each of the following pictures is numbered. Decide if the organism can photosynthesize, or not.

- Write “P” for those capable of photosynthesis and “Non: for those who are not.

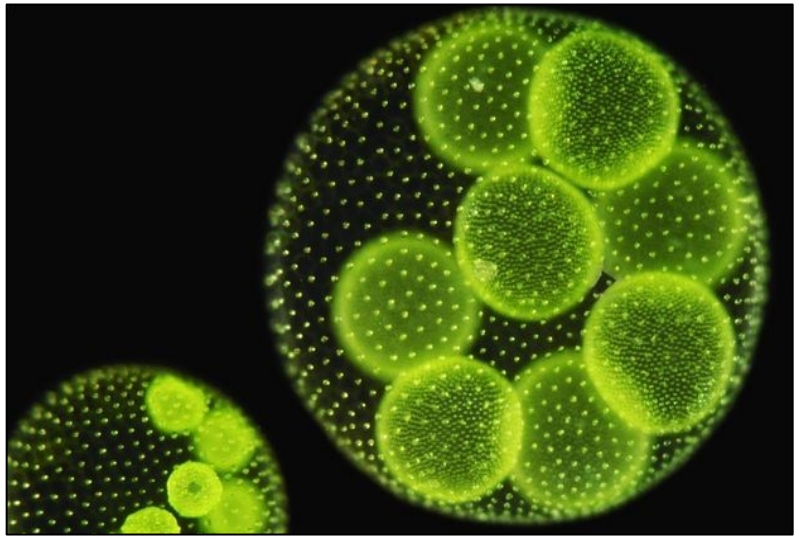

1

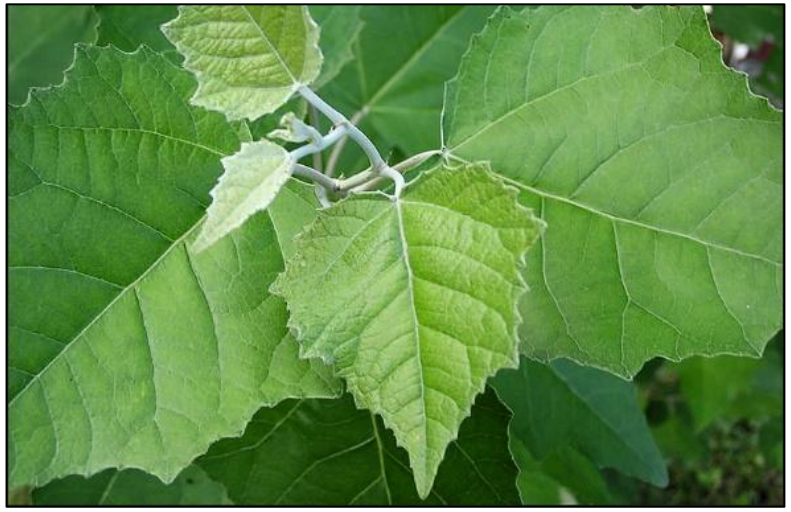

2

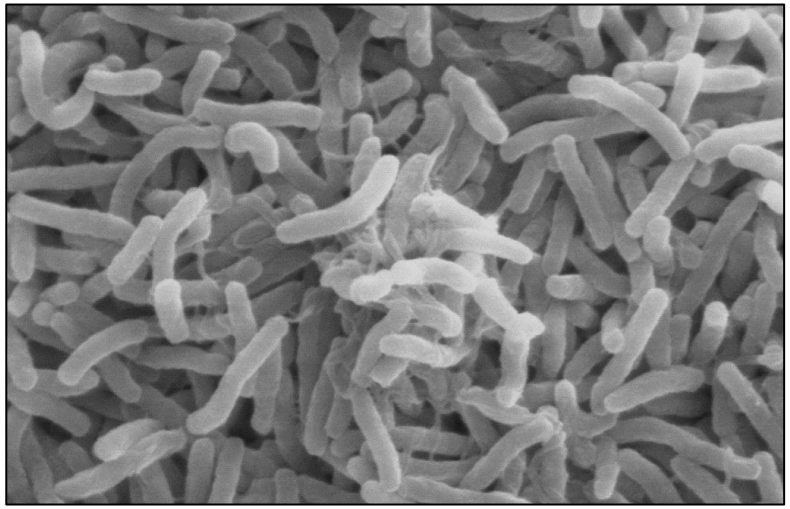

3

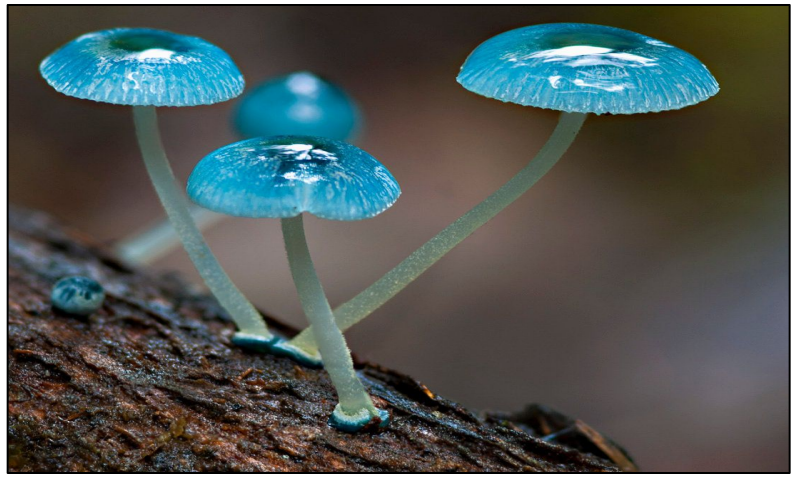

4

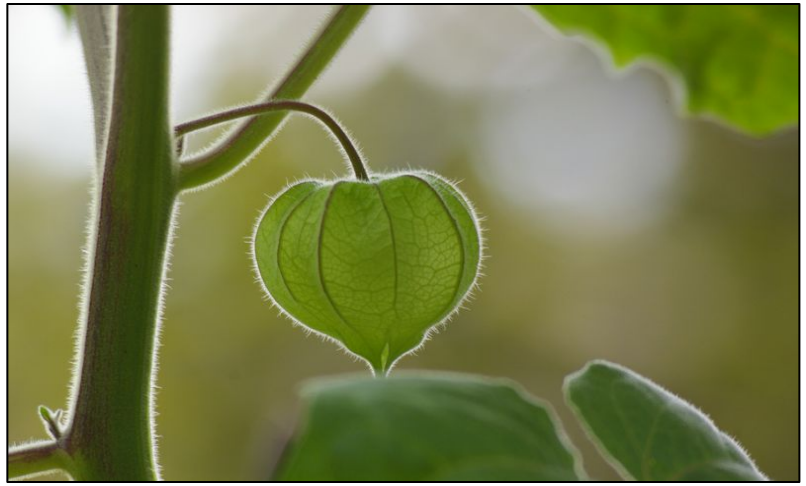

5

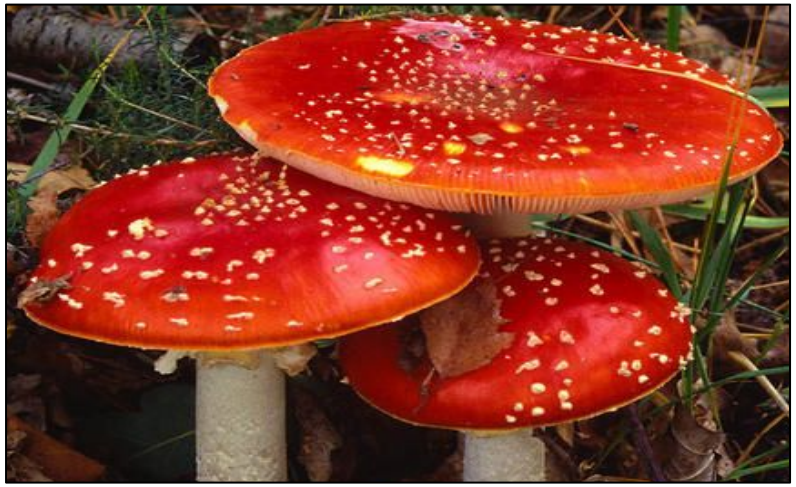

6

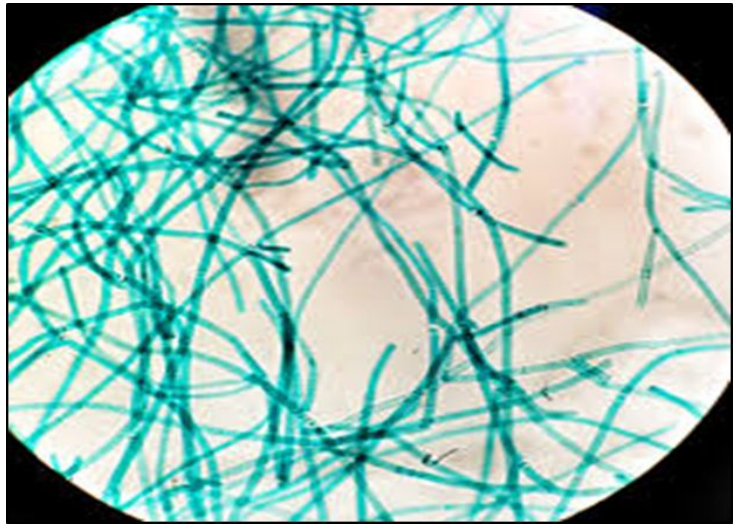

7

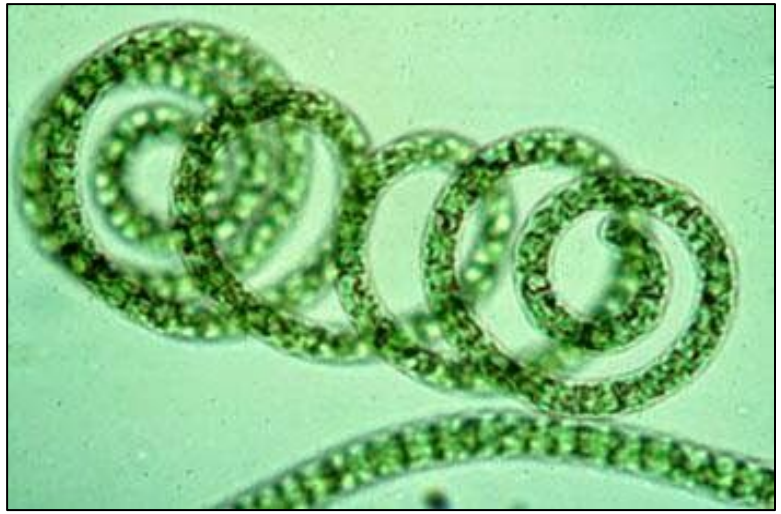

8

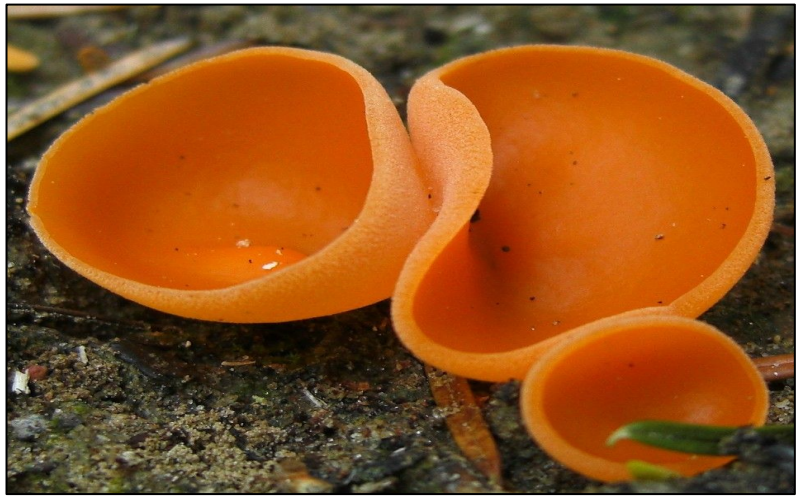

9

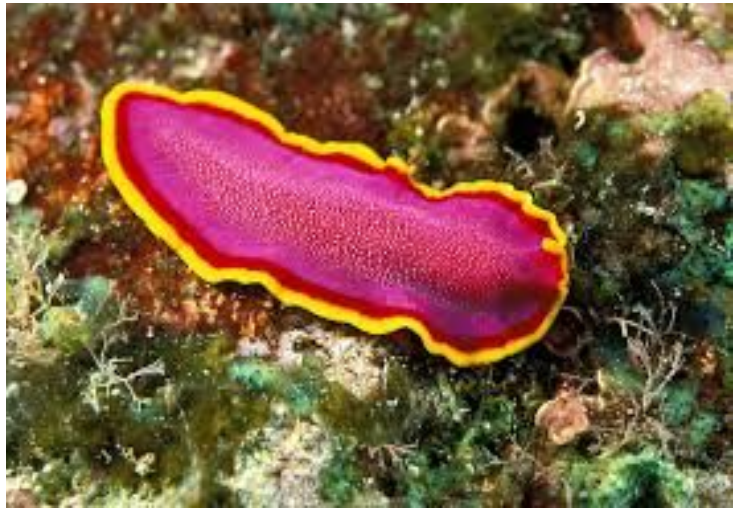

10

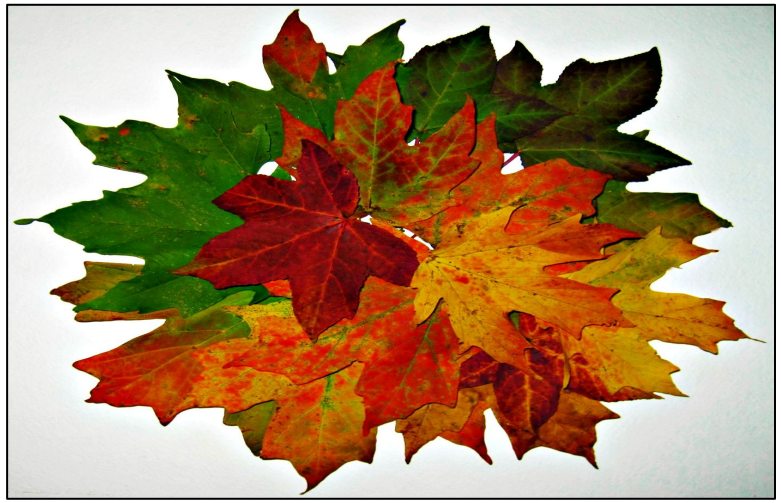

11

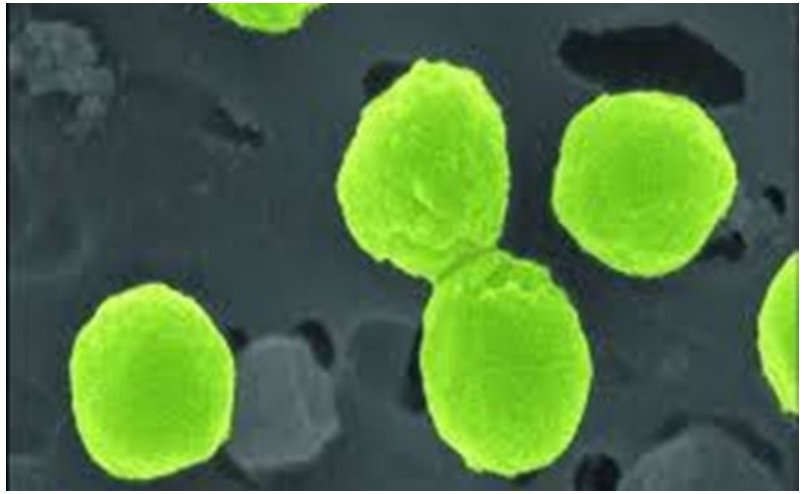

12

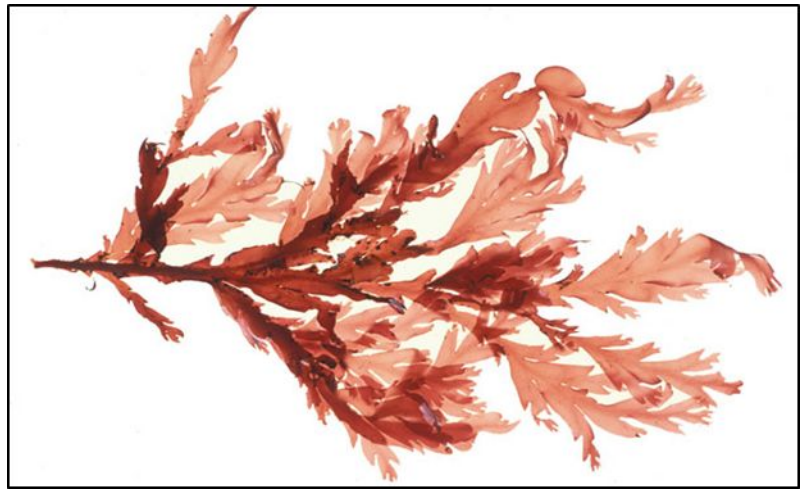

13

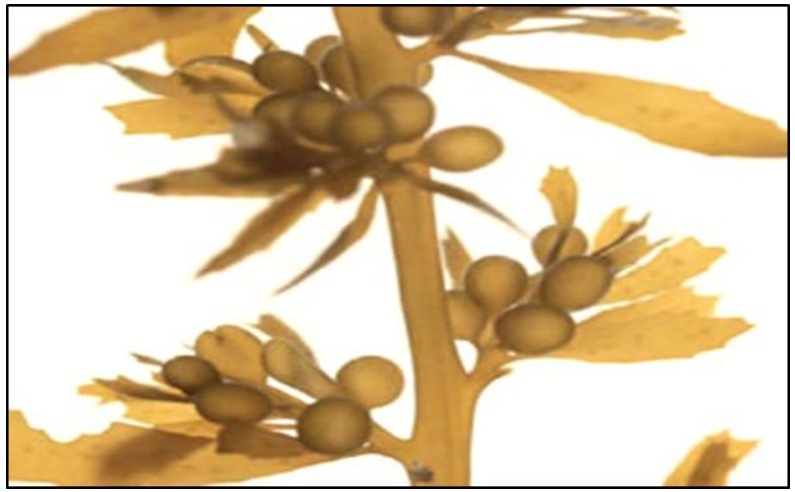

14

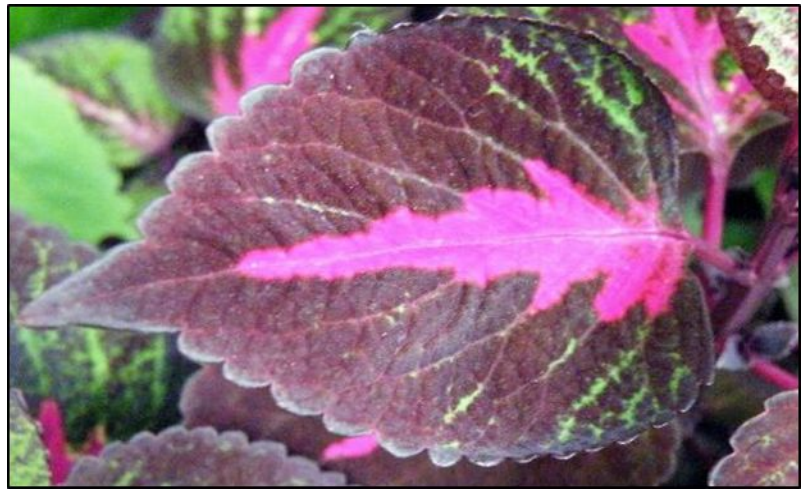

15

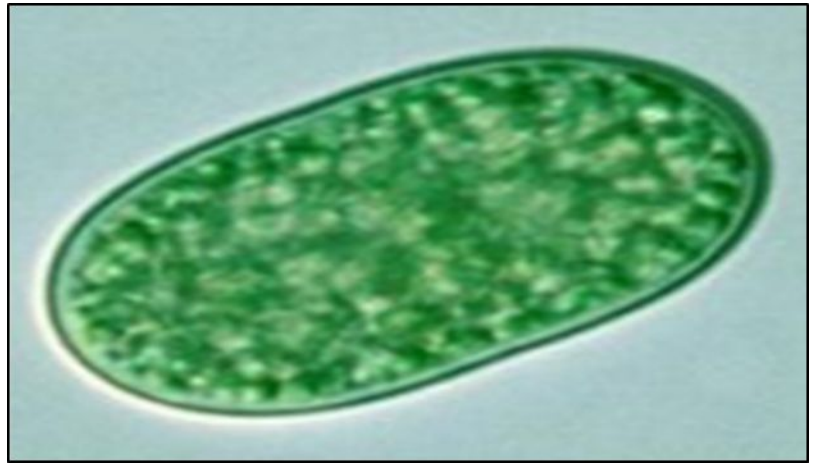

16

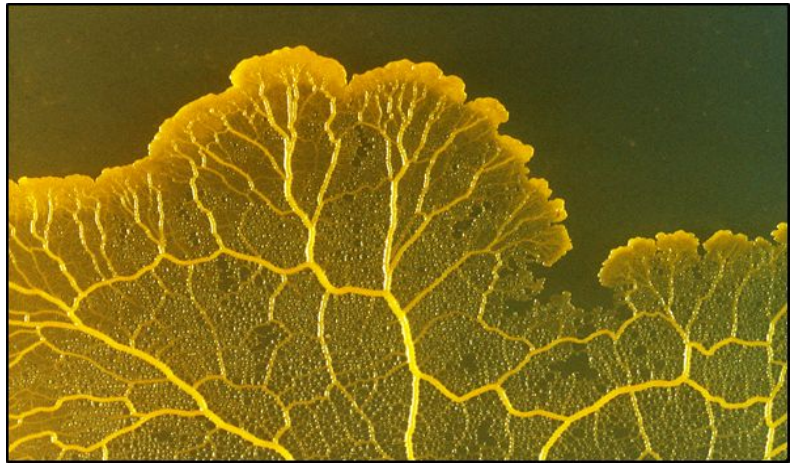

17

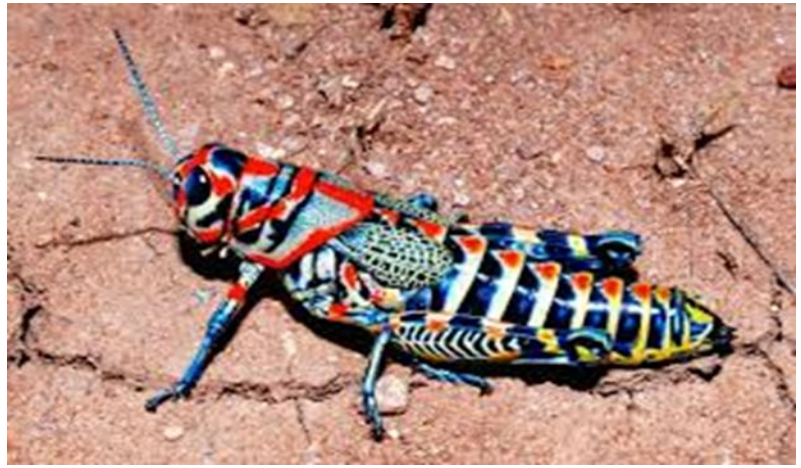

18

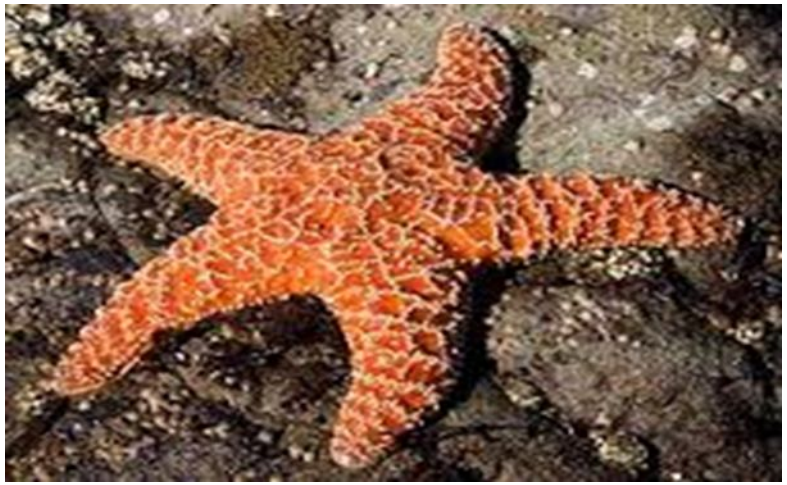

19

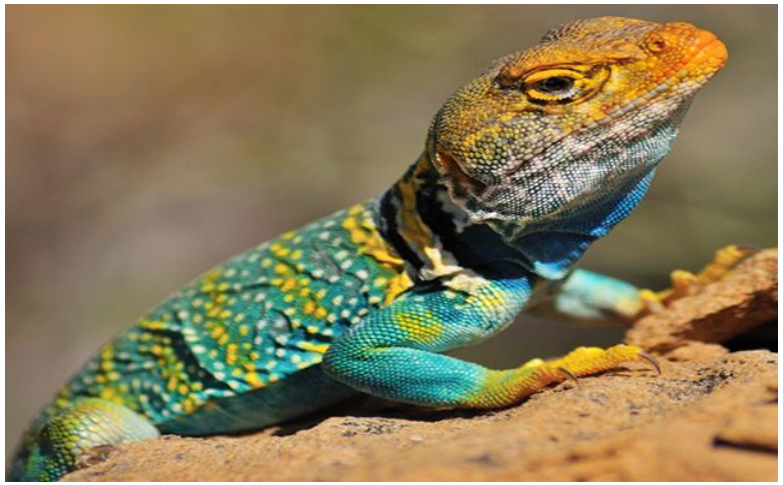

20

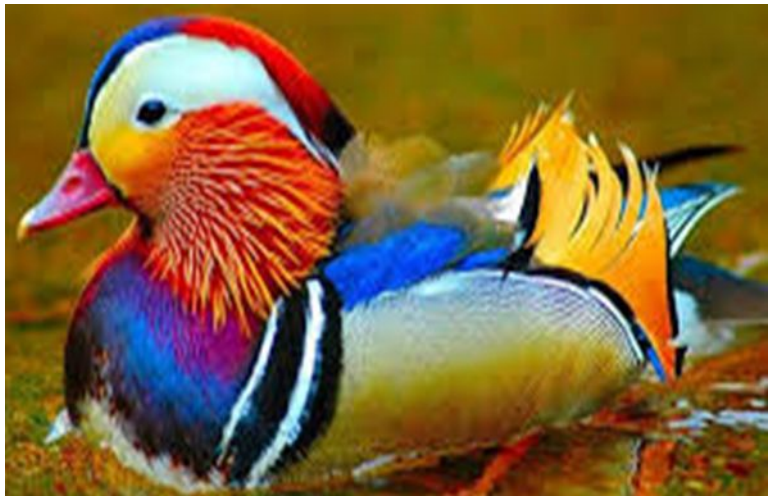

21

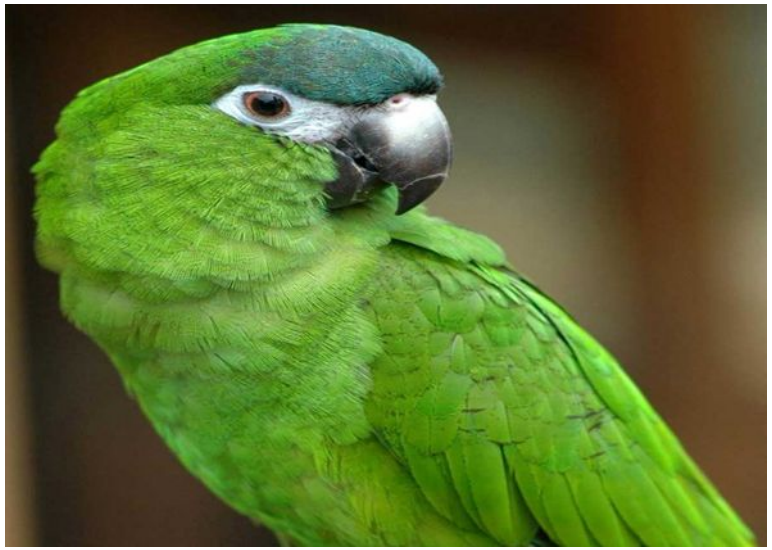

22

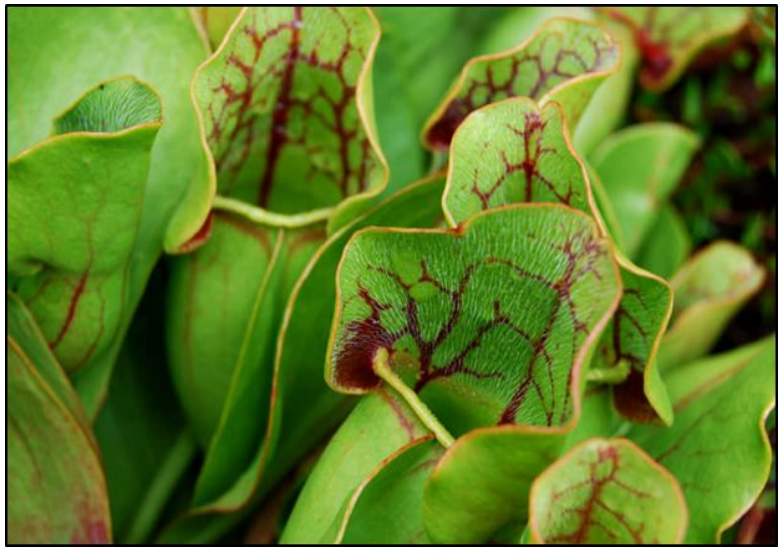

23

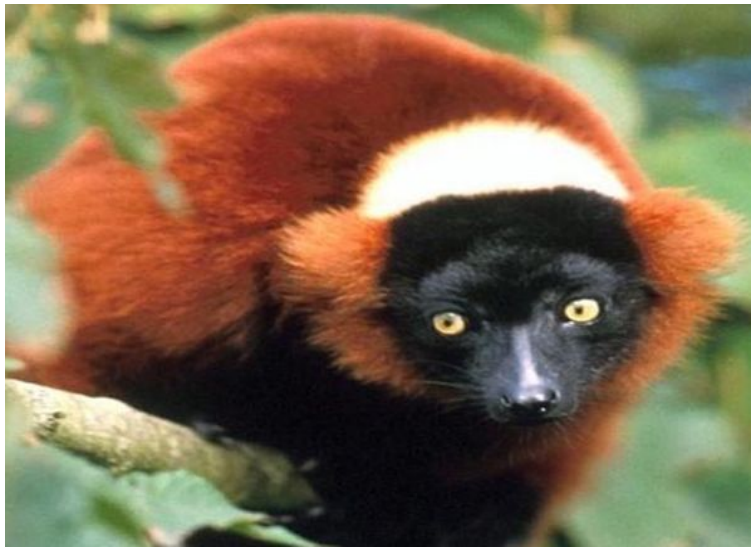

24

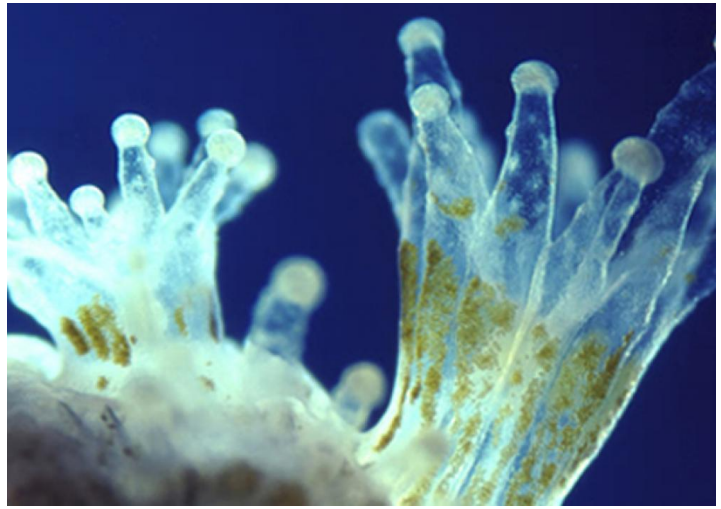

25

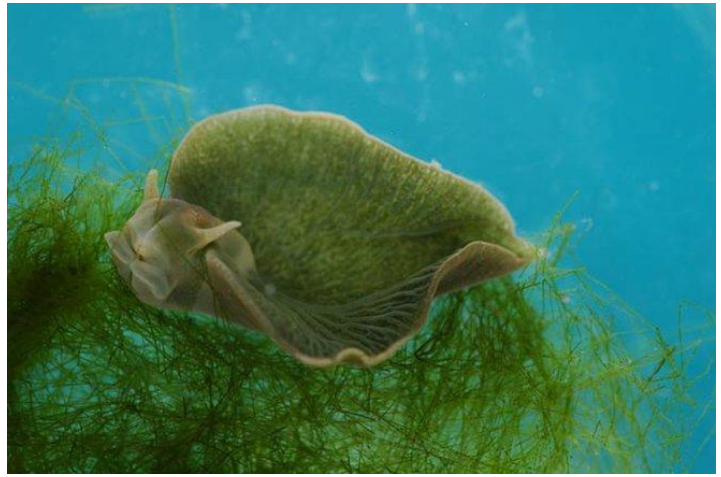

26

- Write a description of how you decided with category each organism fit into.

- Compare your observations to another student or team's list. Circle any number(s) you disagree on.

- Discuss your reason for placing those organisms in the category and make any changes you need to.