Year 1 doubling: draw the spots and write the doubles.

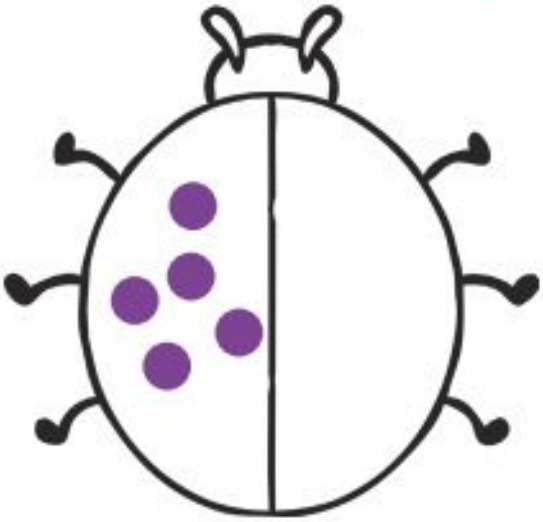

Double 5 is _____

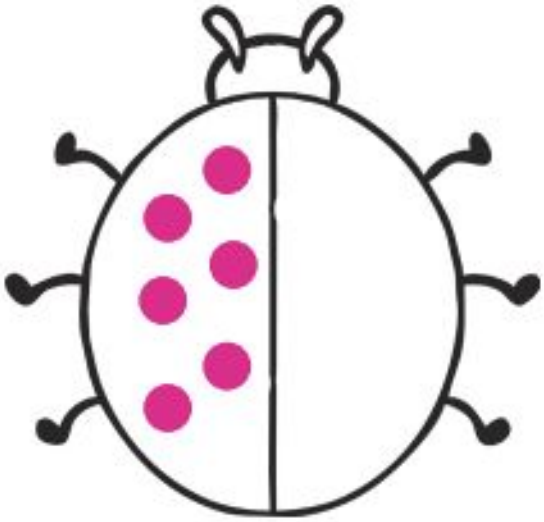

Double 6 is _____

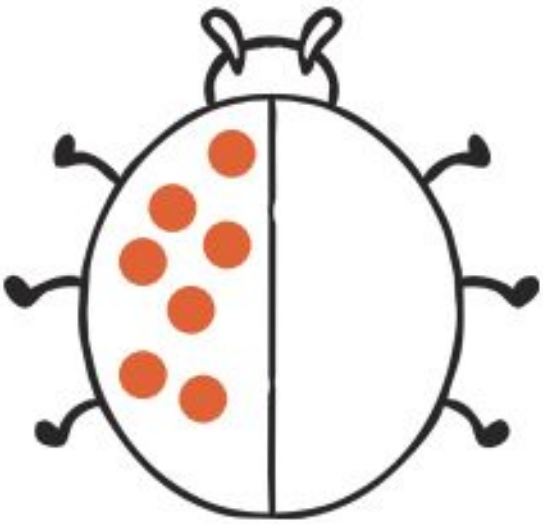

Double 7 is _____

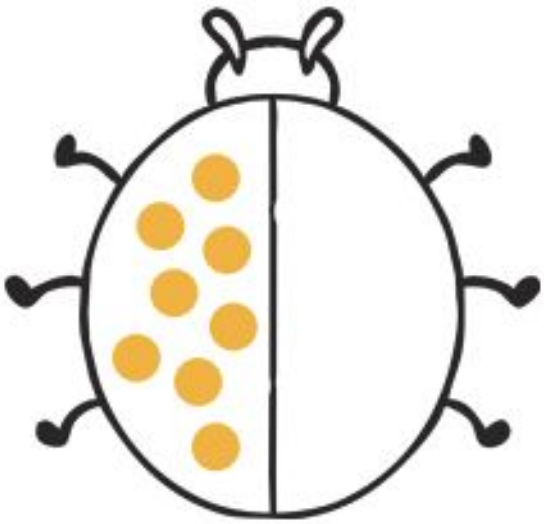

Double 8 is _____

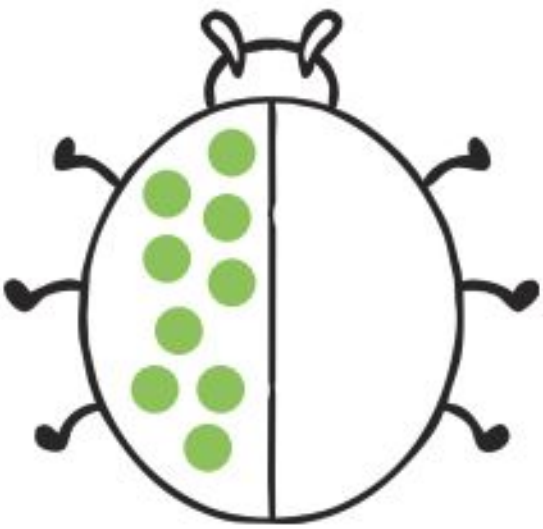

Double 9 is _____

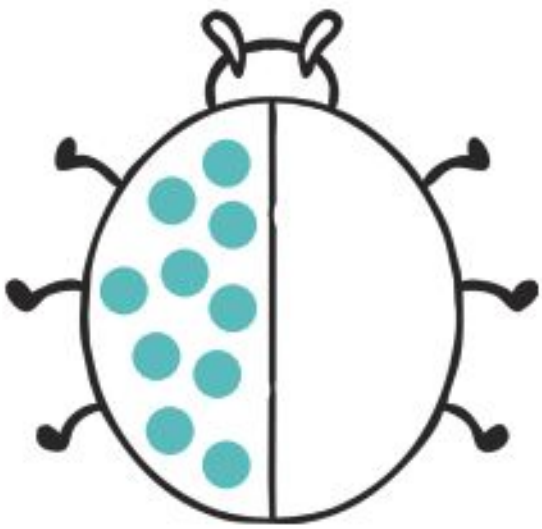

Double 10 is _____

Doubling Numbers

Double the numbers to find the missing number in the top of these bar models.

1.

1	1

2.

2	2

3.

3	3

4.

4	4

5.

5	5

6.

6	6

7.

7	7

8.

8	8

9.

9	9

10.

10	10

Tips:

- **Use counters**
- **Use your fingers - hold up the number and count in 2s to double it**