Name: **Date:** **Period:**

COLOR VARIATION OVER TIME IN ROCK POCKET MOUSE POPULATIONS

INTRODUCTION A typical rock pocket mouse is about 170 millimeters long from nose to rump, shorter than an average pencil. And at just 15 grams, this tiny mouse weighs about as much as a handful of paper clips. Rock pocket mice, however, have had an enormous impact on science. What's so special about them? You can find populations of rock pocket mice all over the Sonoran Desert in the southwestern United States. There are two common varieties—a light-colored variety and a dark-colored variety. There are also two major colors of substrate, or surface materials, that make up the desert floor. Most of the landscape consists of light-colored sand and rock, but patches of dark volcanic rocks that formed from cooling lava flows are found, separated by several kilometers of light- colored substrate.

As a class, we will watch the Howard Hughes Medical Institute's short film (done as a class) The Making of the Fittest: Natural Selection and Adaptation. (https://www.youtube.com/watch?v=wrTXvrKBlbc&feature=youtu.be) As you watch, look for an explanation for the differences among the illustrations that will help you confirm that the order in which you arranged the illustrations is correct. Think about the following as you watch the film:

• Why are some mice light colored and some mice dark colored?

• Does fur color provide any selective advantage or disadvantage?

• What can explain the differences among the illustrations?

PROCEDURE The illustrations (see the last 4 pages of this document) represent snapshots of rock pocket mouse populations. Each full-page illustration shows the color variation at two different locations, A and B, at a particular moment in time. (Note: The images are out of order.)

1. Count the number of light-colored and dark-colored mice present at each location at each moment in time. **Record your counts in the spaces provided at the top of each illustration.**

2. Place the illustrations in what you think is the correct order from oldest to most recent. **Indicate your order by bolding the appropriate number under the illustration.**

Name: **Date:** **Period:**

---

3. Using what you learned by watching the film, check the order in which you arranged the illustrations. Change the order as necessary. Once you are satisfied that you are correct, fill out the data table below using the counts you recorded above the illustrations.

Number of Mice at Different Locations

		Sequence			
		First (Oldest) 2	Second 4	Third 3	Fourth (most recent) 1
Location A	Number of Mice with Light Fur				
	Number of Mice with Dark Fur				
Location B	Number of Mice with Light Fur				
	Number of Mice with Dark Fur				

Name: **Date:** **Period:**

4.

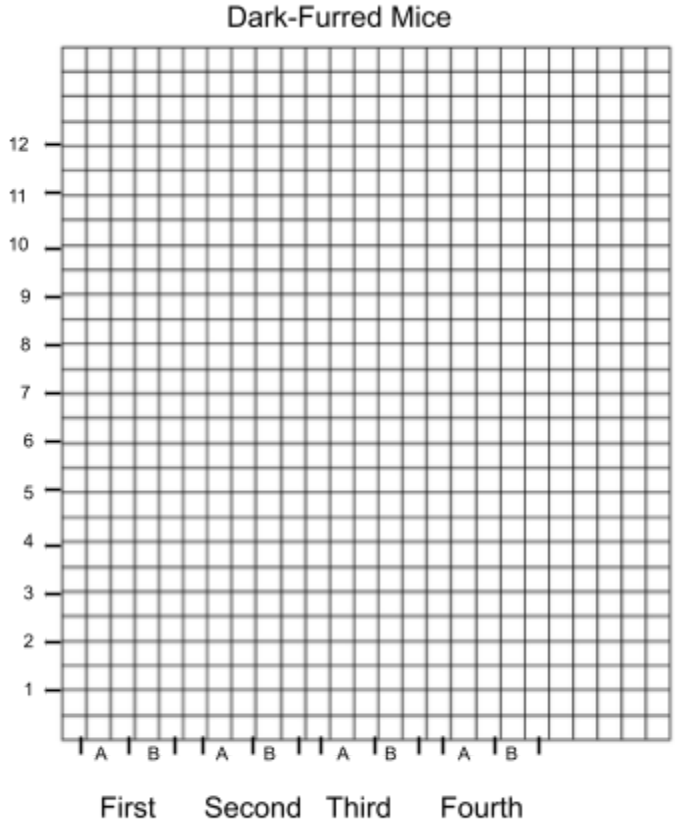

Use Google Drawings to prepare **two bar graphs** based on the data that shows the distribution of the mice at locations A and B through time.

Rock Pocket Mouse Variations ____/15

Name: **Date:** **Period:**

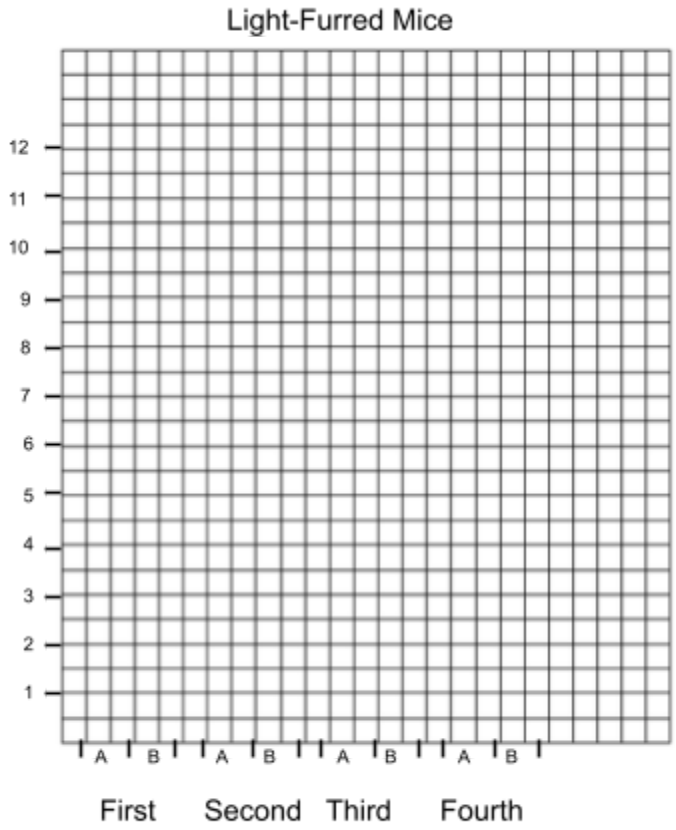

Color Variation over Time in Rock Pocket Mouse Populations

Rock Pocket Mouse Variations ____/15

Name: **Date:** **Period:**

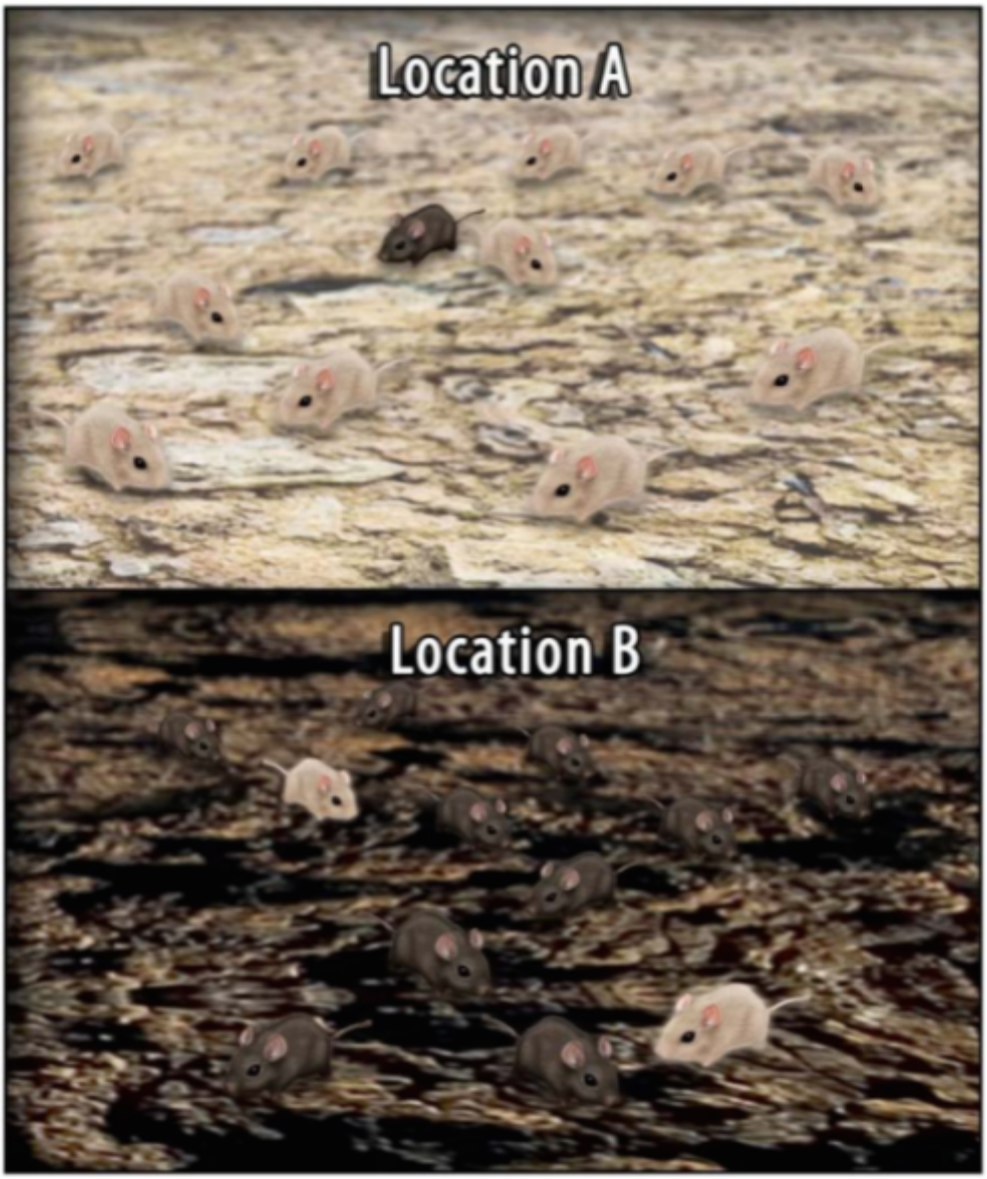

1

Location A: Number of mice with light-colored fur _____ Number of mice with dark-colored fur _____

Location B: Number of mice with light-colored fur _____ Number of mice with dark-colored fur _____

When all four illustration pages are placed in order, this one is the [first (oldest)] [second] [third] [fourth (most recent)]. (**bold** the appropriate number.)

Color Variation over Time in Rock Pocket Mouse Populations

Name: **Date:** **Period:**

2

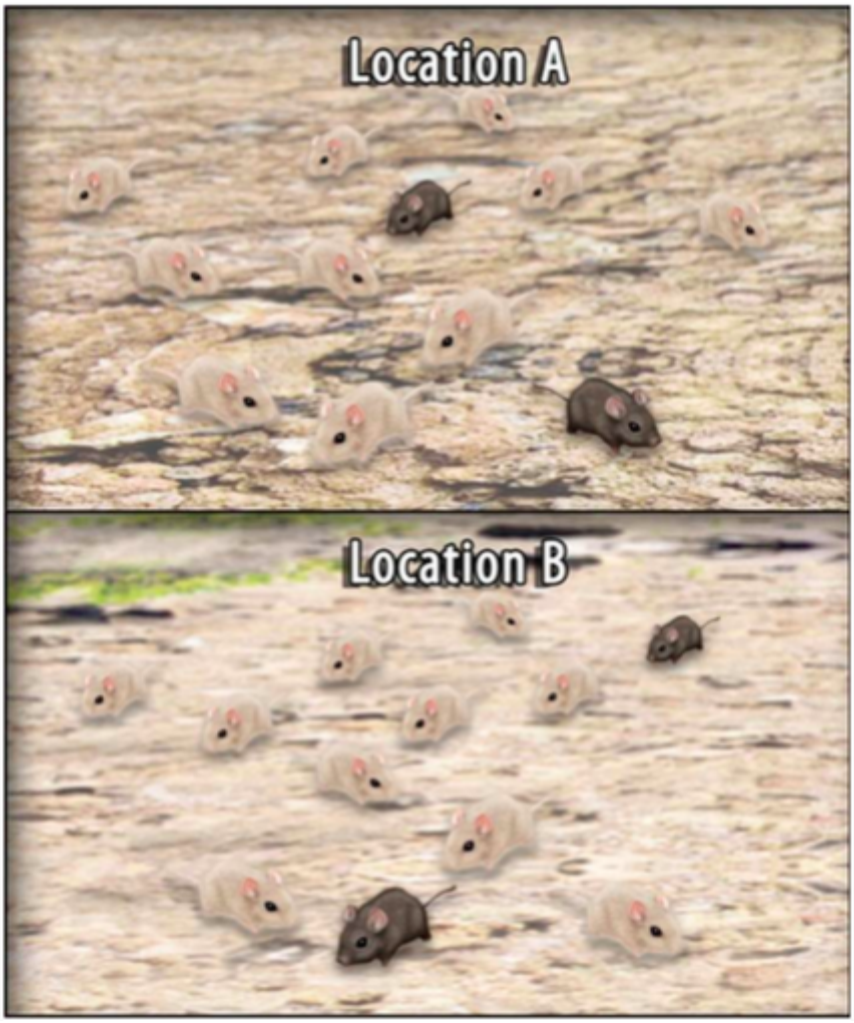

Location A: Number of mice with light-colored fur _____ Number of mice with dark-colored fur _____

Location B: Number of mice with light-colored fur _____ Number of mice with dark-colored fur _____

When all four illustration pages are placed in order, this one is the [first (oldest)] [second] [third] [fourth (most recent)]. (**bold** the appropriate number.)

Name: **Date:** **Period:**

3

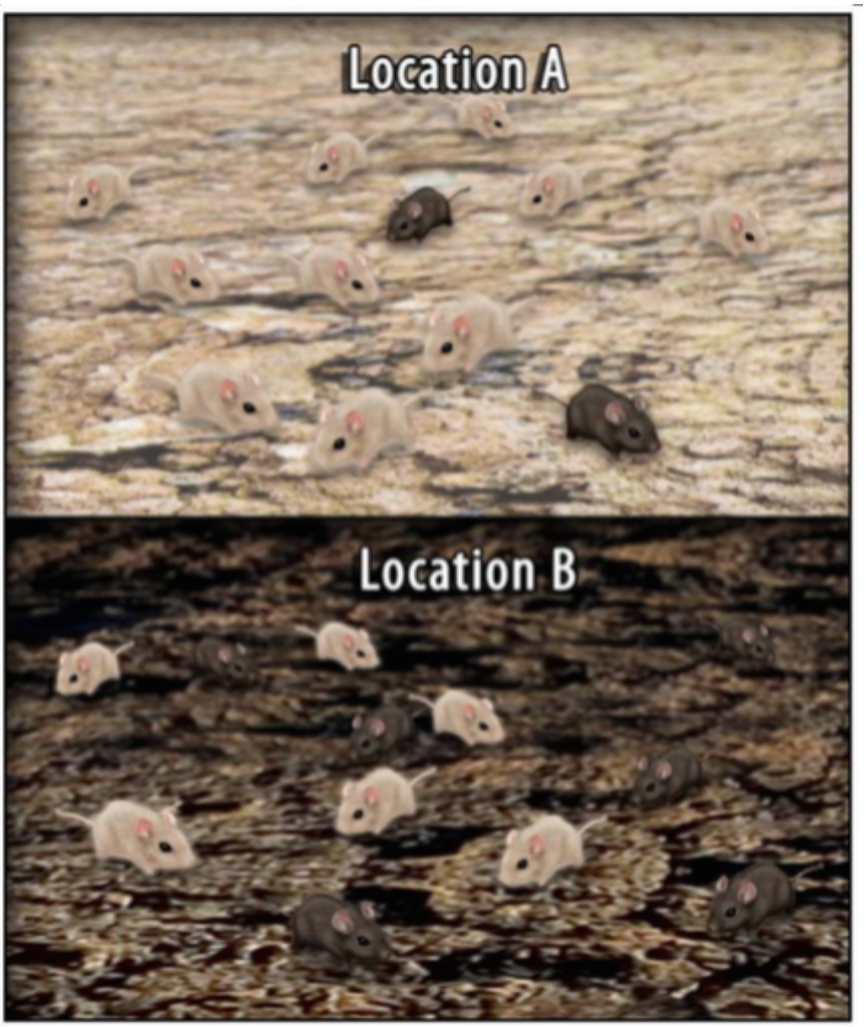

Location A: Number of mice with light-colored fur _____ Number of mice with dark-colored fur _____

Location B: Number of mice with light-colored fur _____ Number of mice with dark-colored fur _____

When all four illustration pages are placed in order, this one is the [first (oldest)] [second] [third] [fourth **(most recent)]**. (**bold** the appropriate number.)

Name: **Date:** **Period:**

4

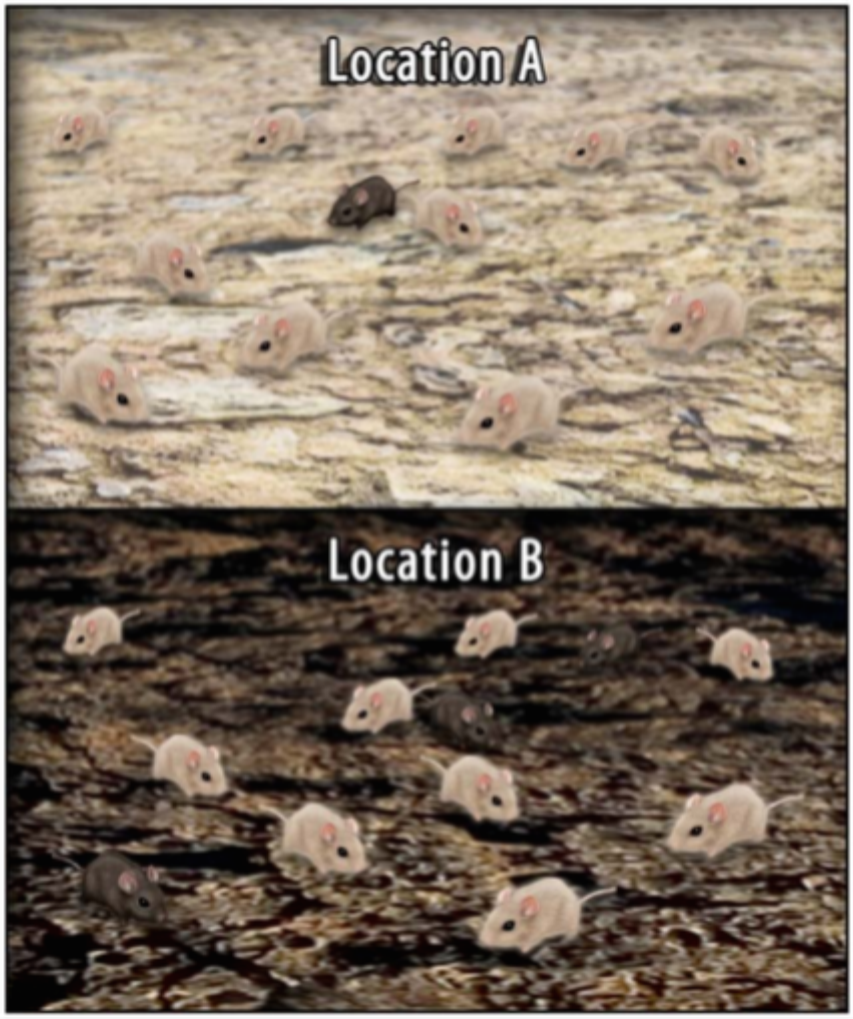

Location A: Number of mice with light-colored fur _____ Number of mice with dark-colored fur _____

Location B: Number of mice with light-colored fur _____ Number of mice with dark-colored fur _____

When all four illustration pages are placed in order, this one is the [first (oldest)] [second] [third] [fourth (most recent)]. (**bold** the appropriate number.)

Rock Pocket Mouse Variations ____/15

Name: **Date:** **Period:**

QUESTIONS

1. Explain why a rock pocket mouse's color influences its overall fitness. Remember that "fitness" is defined by an organism's ability to survive and produce offspring.

2. Explain the presence of dark-colored mice at location A. Why didn't this phenotype become more common in the population?

3. Write a scientific summary that describes changes in the rock pocket mouse populations at location B. Your summary should include

- a description of how the population has changed over time,
- an explanation of what caused the changes, and
- a prediction that describes what the population will look like 100 years in the future. Base your prediction on trends in the data you have organized. You can assume that environmental conditions do not change over the 100 years.

4. Use the data and what you have learned about evolution to explain how mutation is a random process, but natural selection is not random.