Grade 2 Module 8 Topic C Quiz Name _____

1.

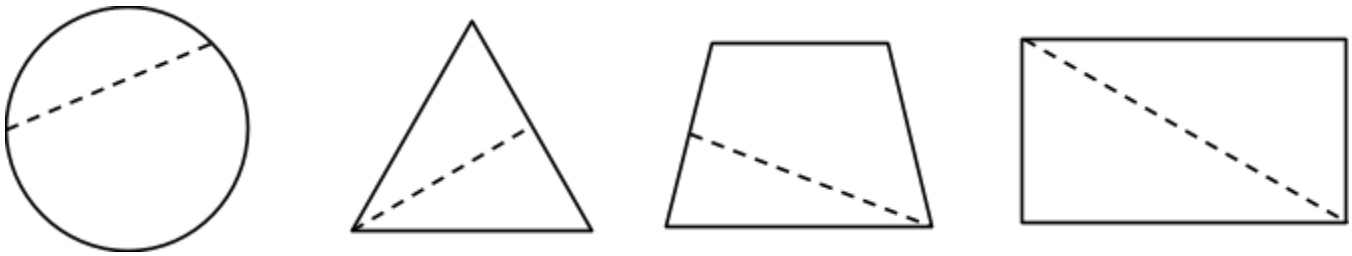

For the shapes that are split into two equal shares, shade ONE half of each shape.

2. Partition and shade the following shapes as indicated. Each rectangle or circle is one whole.

2 thirds

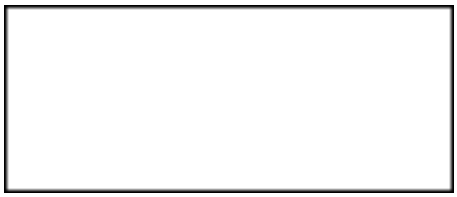

1 third

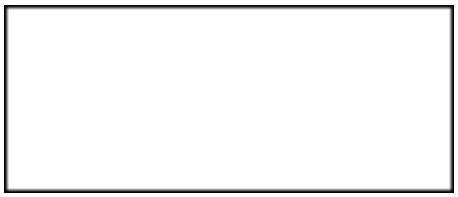

3 fourths

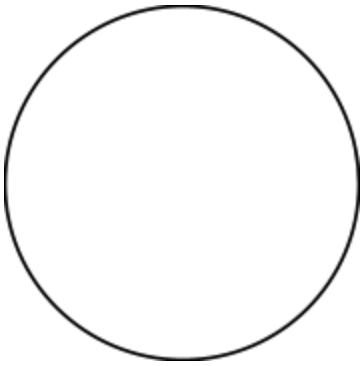

1 fourth

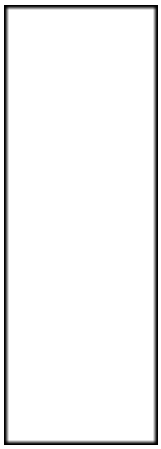

3.

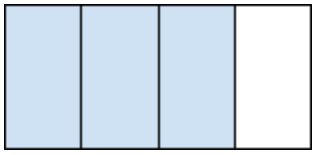

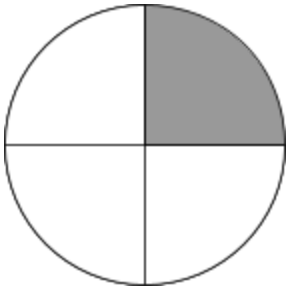

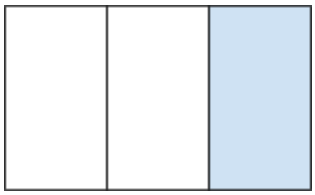

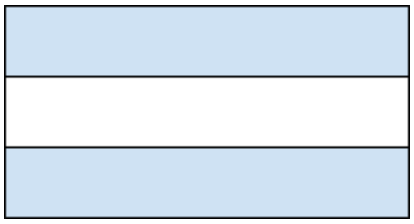

What fraction do you need to color so that 1 whole is shaded?

4. Partition the shapes in TWO different ways to show the equal shares.

2 halves		
3 thirds		
4 fourths		