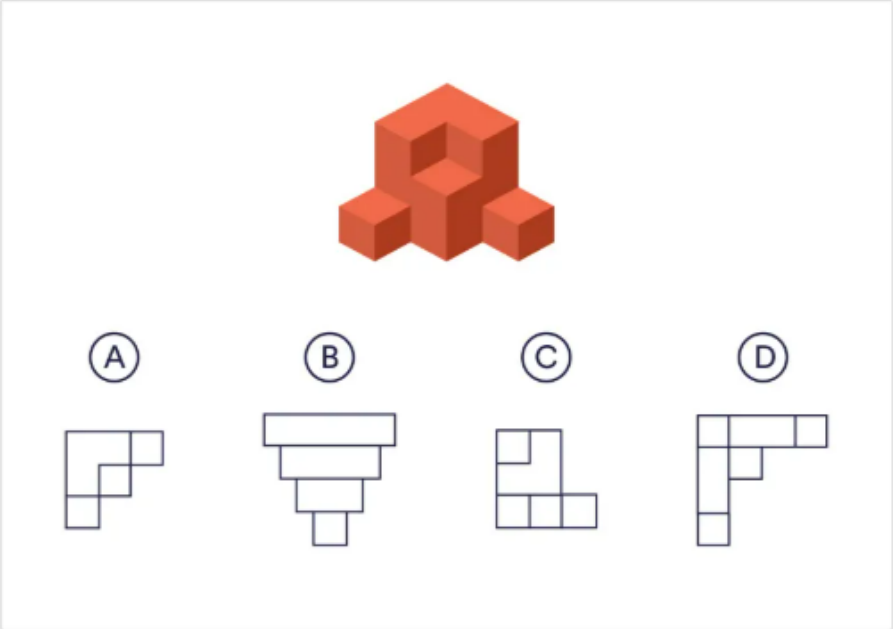

Q1) What would the 3D shape look like from above?

A, B, C, D

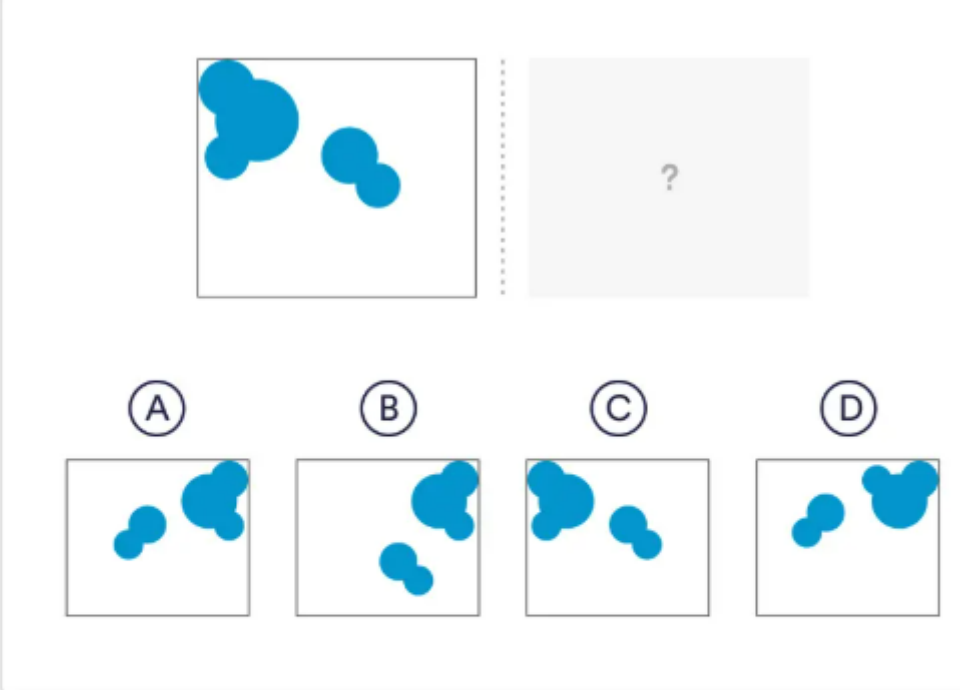

Q2) Which of the given shapes is the correct mirror image?

A, B, C, D

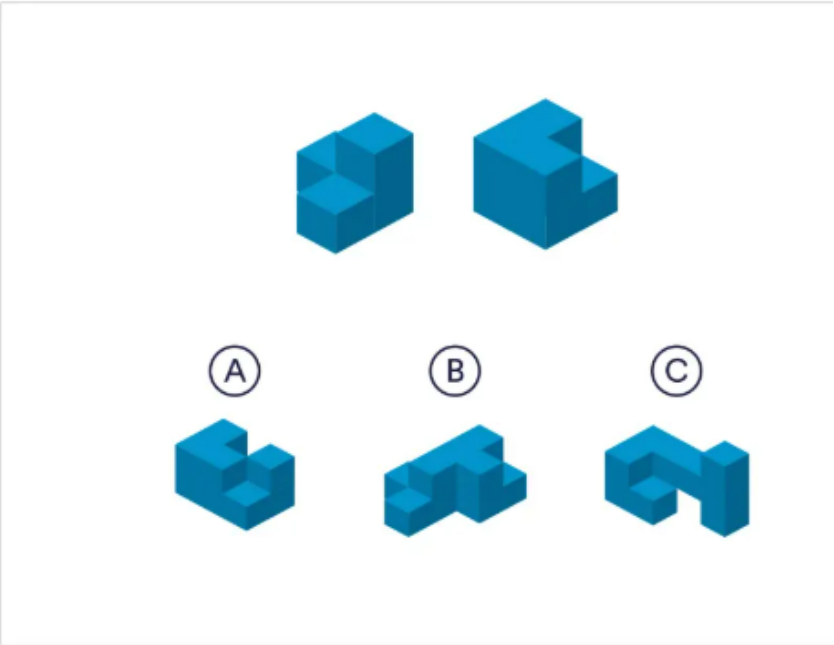

Q4)

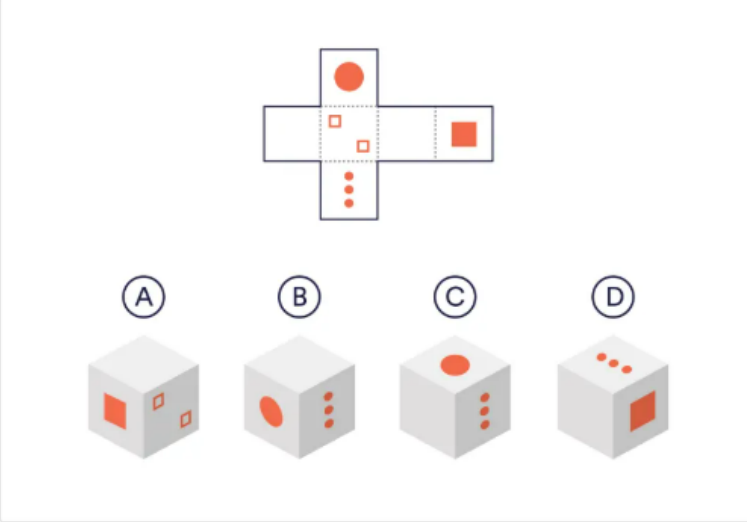

Choose the shape that could be the result if these two shapes were combined and no other changes were made.

A, B, C, D

Q5) If the net was folded into a cube, which of the given shapes would it look like?

A, B, C, D

Answers

Q1 A
Q2 A

Q4 B
Q5 D