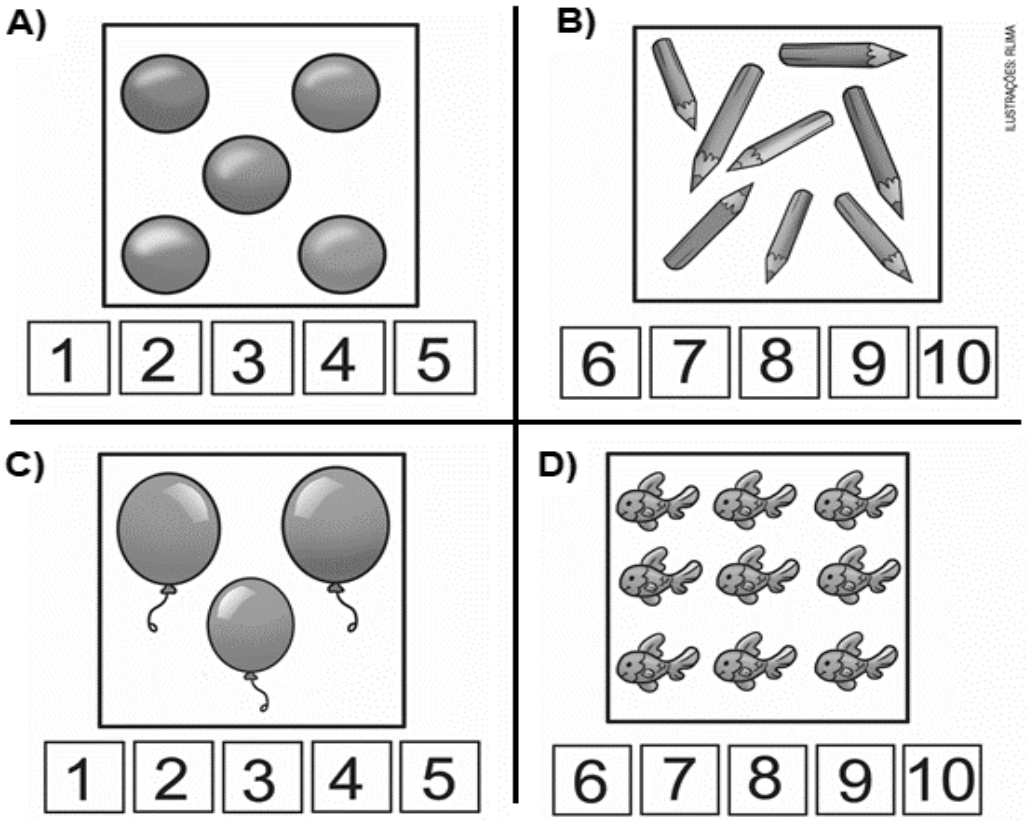

PINTE O QUADRINHO CORRESPONDENTE À QUANTIDADE DE OBJETOS DE CADA ITEM.

Suporte Geográfico

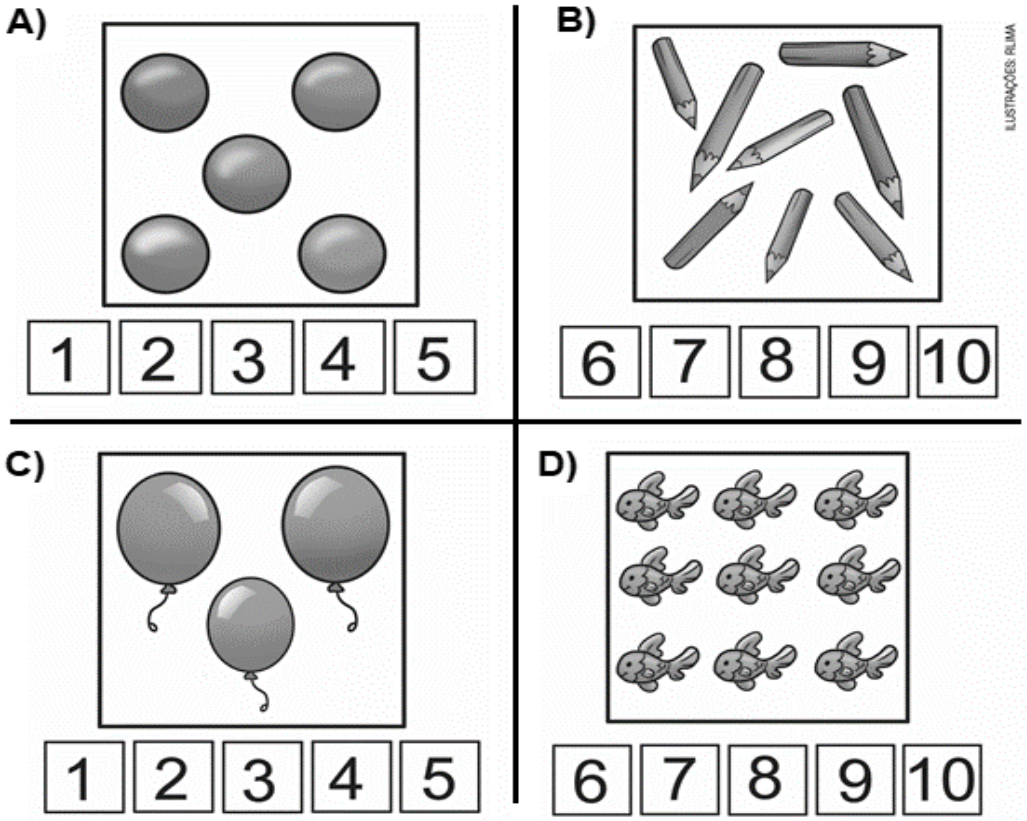

PINTE O QUADRINHO CORRESPONDENTE À QUANTIDADE DE OBJETOS DE CADA ITEM.

Suporte Geográfico