Adding & Multiplying #1

Name: _____

Write the addition and multiplication sentences.

1.

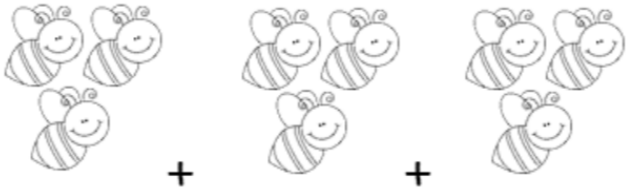

_____ + _____ + _____ = _____

_____ X _____ = _____

How many groups? How many in each group?

2.

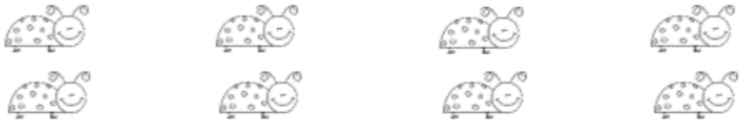

_____ + _____ + _____ + _____ = _____

_____ X _____ = _____

How many groups? How many in each group?

3.

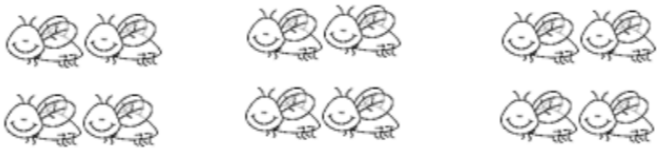

_____ + _____ + _____ = _____

_____ X _____ = _____

How many groups? How many in each group?