Programming 11
While Loop Assignment

Write static mode processing sketches that recreate the following patterns with while loops!

1.

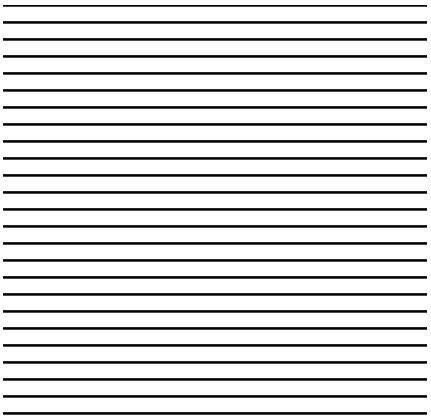

Horizontal Lines

2.

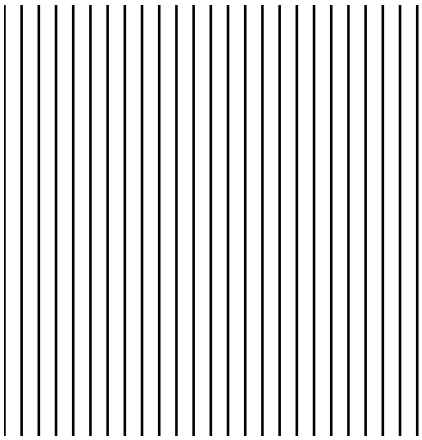

Vertical Lines

3.

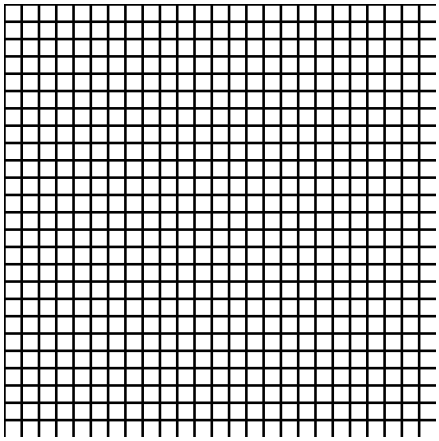

The Grid

4.

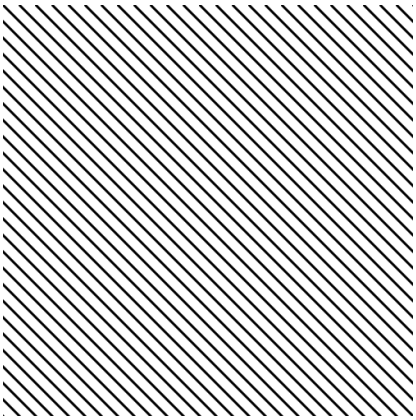

Diagonal Lines

5.

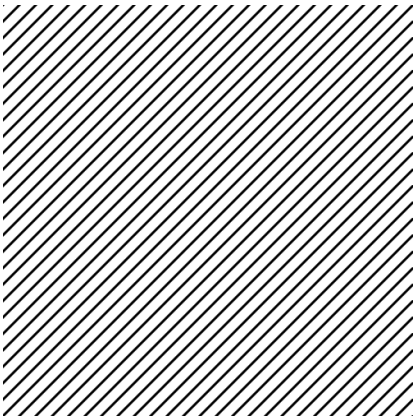

Reverse Diagonal Lines

6.

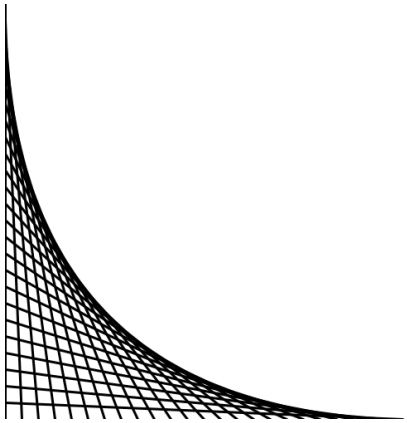

The Curve

7.

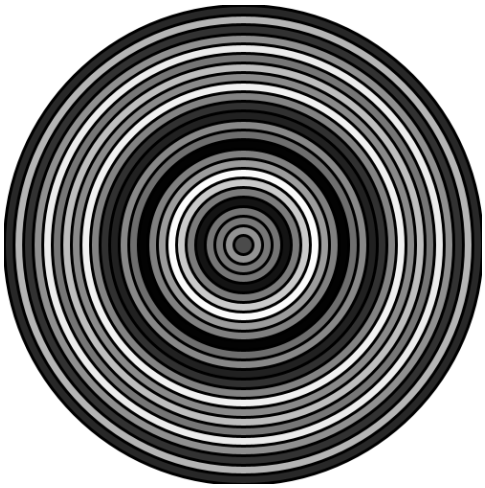

Concentric Circles

8.

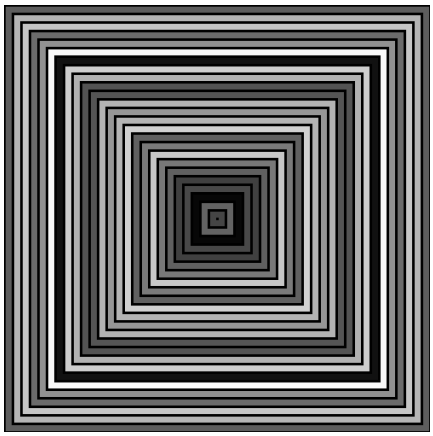

Concentric Squares

9. Write a loop that prints out the numbers from 9 to 99 to the console.

10. Write a loop that prints out the first 10 powers of 2